Key of _____ Major

1.

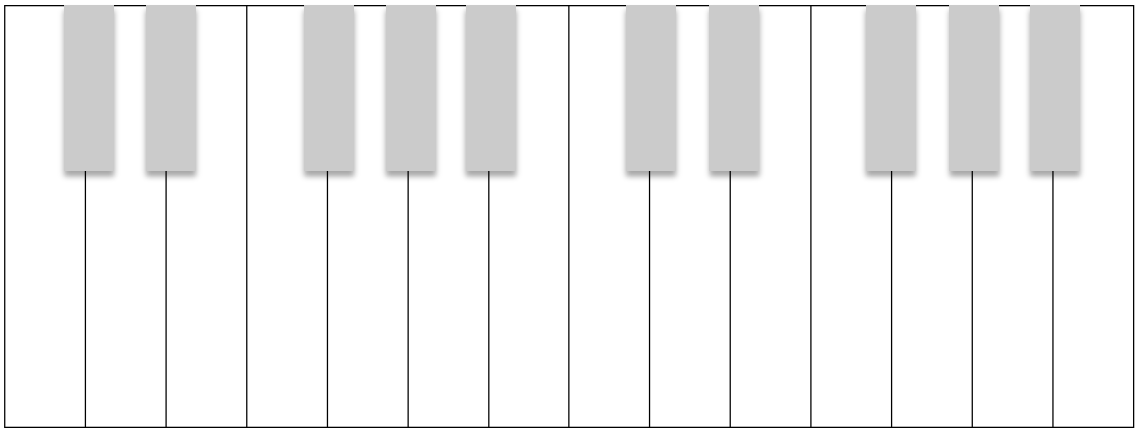

Please write down the fingerings for both R.H. and L.H on the keyboard.

R.H.

L.H.

2.

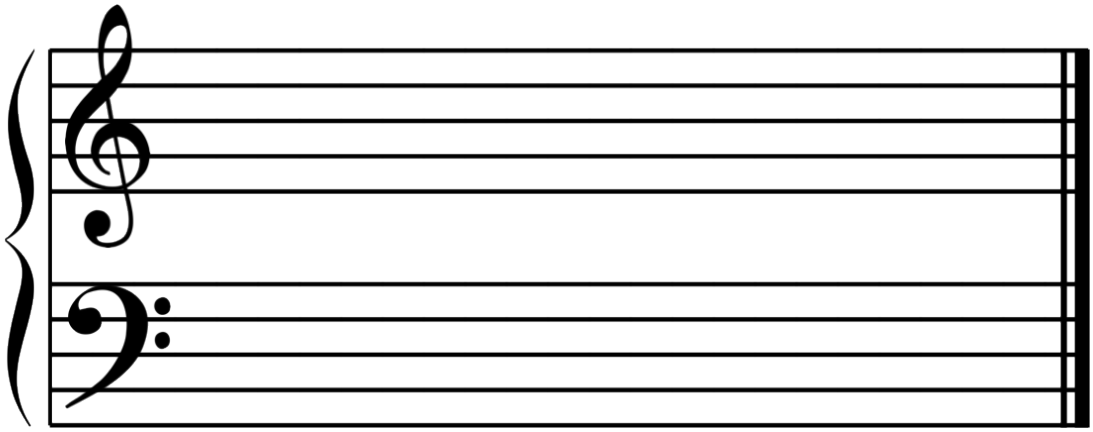

Write both treble and bass major ascending scales.

3.

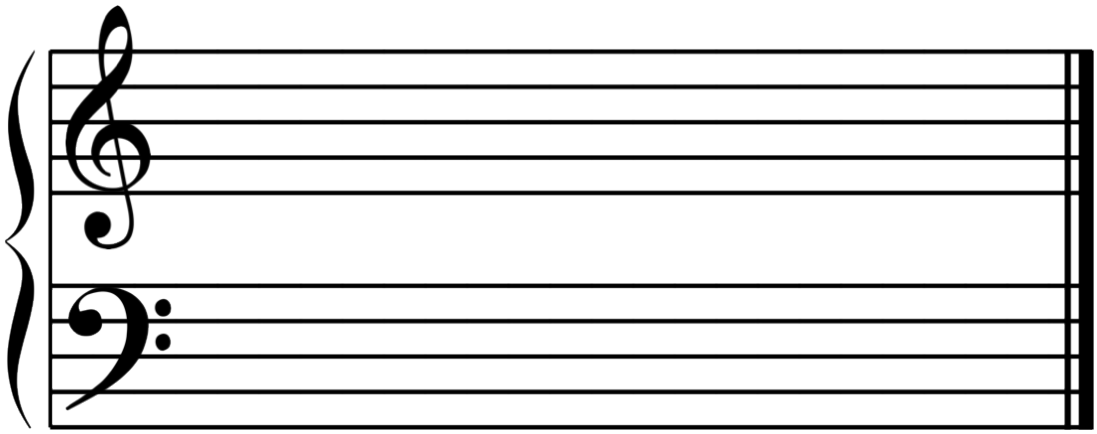

Write major triads of root position, 1st and 2nd inversion.

Root 1st inversion 2nd inversion

Copyright© Susan Hong 2015

Key of _____ minor

1.

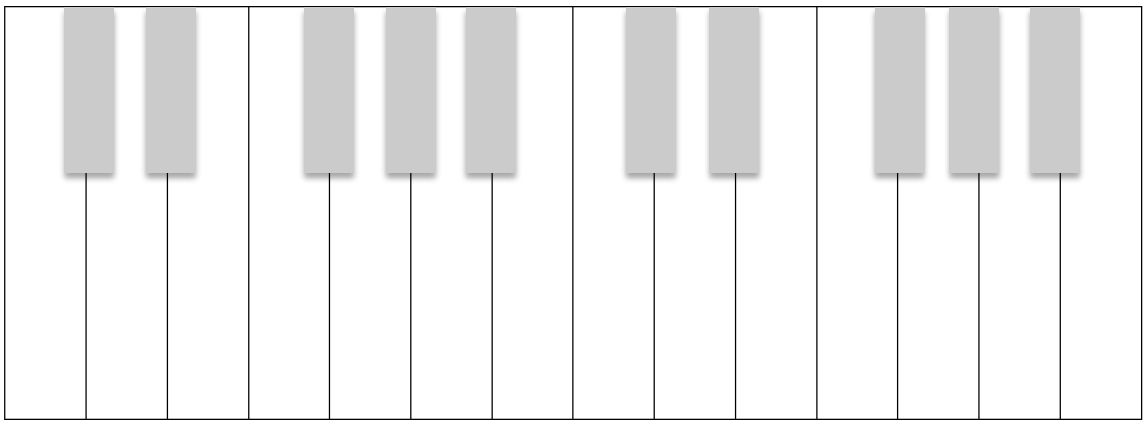

Please write down the fingerings for both R.H. and L.H on the keyboard.

R.H.

L.H.

2.

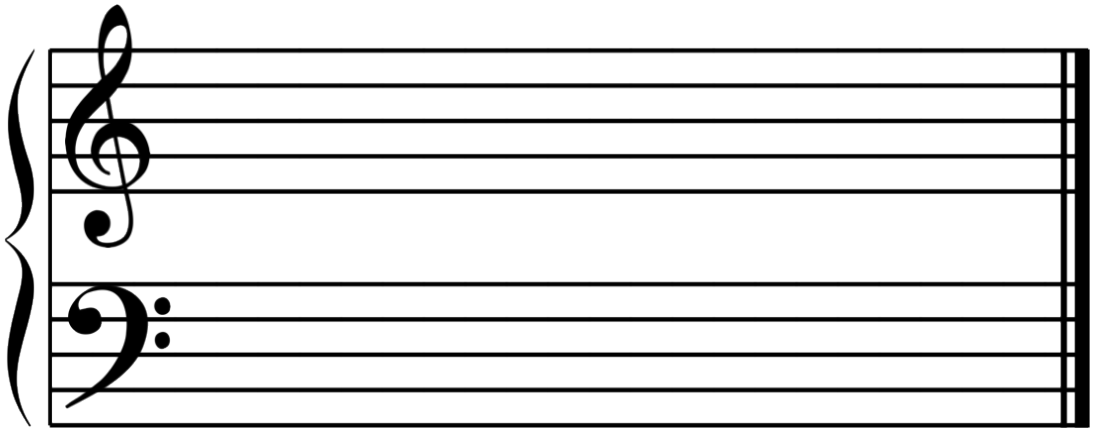

Write both treble and bass minor ascending scales.

3.

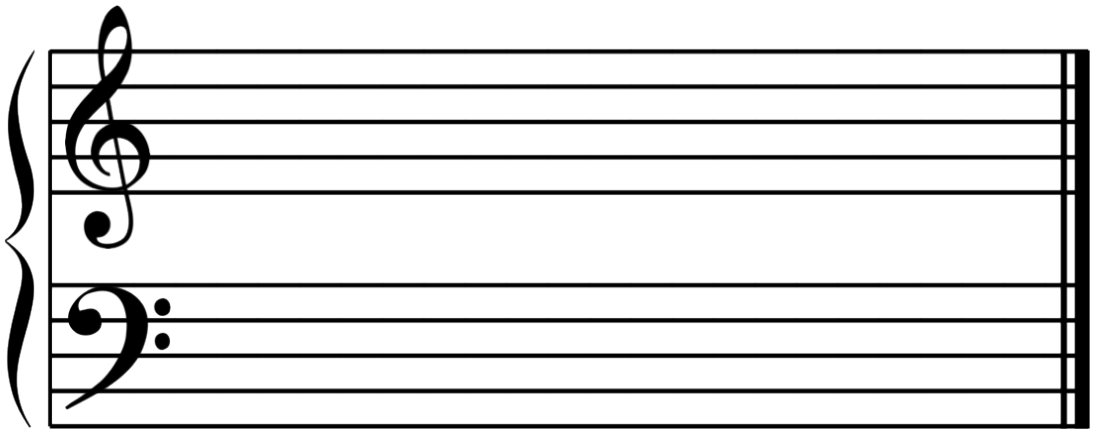

Write minor triads of root position, 1st and 2nd inversion.

Root 1st inversion 2nd inversion

Copyright© Susan Hong 2015